JEE Main 2024 Jan 29 (Shift 2) Question Paper

---

1. Let $A = \begin{bmatrix} 2 & 1 & 2 \\ 6 & 2 & 11 \\ 3 & 3 & 2 \end{bmatrix}$ **and** $P = \begin{bmatrix} 1 & 2 & 0 \\ 5 & 0 & 2 \\ 7 & 1 & 5 \end{bmatrix}$**. The sum of the prime factors of** $|P^{-1}AP - 2I|$ **is equal to:**

(1) 26

(2) 27

(3) 66

(4) 23

---

2. Number of ways of arranging 8 identical books into 4 identical shelves where any number of shelves may remain empty is equal to:

(1) 18

(2) 16

(3) 12

(4) 15

---

3. Let $P(3, 2, 3)$**,** $Q(4, 6, 2)$**, and** $R(7, 3, 2)$ **be the vertices of** $\triangle PQR$**. Then, the angle** $\angle QPR$ **is:**

collegedunia
India's largest Student Review Platform

(1) $\frac{\pi}{6}$

(2) $\cos^{-1}\left(\frac{7}{18}\right)$

(3) $\cos^{-1}\left(\frac{1}{18}\right)$

(4) $\frac{\pi}{3}$

---

4. If the mean and variance of five observations are $\frac{24}{5}$ and $\frac{194}{25}$ respectively, and the mean of the first four observations is $\frac{7}{2}$, then the variance of the first four observations is equal to:

(1) $\frac{4}{5}$

(2) $\frac{77}{12}$

(3) $\frac{5}{4}$

(4) $\frac{105}{4}$

---

5. The function $f(x) = 2x + 3(x)^{\frac{2}{3}}, x \in \mathbb{R}$, has

(1) exactly one point of local minima and no point of local maxima

(2) exactly one point of local maxima and no point of local minima

(3) exactly one point of local maxima and exactly one point of local minima

(4) exactly two points of local maxima and exactly one point of local minima

---

6. Let r and θ respectively be the modulus and amplitude of the complex number $z = 2 - i\left(2\tan\frac{5\pi}{8}\right)$. Then, (r, θ) is equal to:

(1) $\left(2\sec\frac{3\pi}{8}, \frac{3\pi}{8}\right)$

(2) $\left(2\sec\frac{3\pi}{8}, \frac{5\pi}{8}\right)$

(3) $\left(2\sec\frac{5\pi}{8}, \frac{3\pi}{8}\right)$

(4) $\left(2\sec\frac{11\pi}{8}, \frac{11\pi}{8}\right)$

collegedunia
India's largest Student Review Platform

7. The sum of the solutions $x \in \mathbb{R}$ of the equation

$$\frac{3\cos 2x + \cos^3 2x}{\cos^6 x - \sin^6 x} = x^3 - x^2 + 6$$

is:

(1) 0

(2) 1

(3) -1

(4) 3

---

8. Let $\overrightarrow{OA} = \vec{a}, \overrightarrow{OB} = 12\vec{a} + 4\vec{b}$ and $\overrightarrow{OC} = \vec{b}$, where O is the origin. If S is the parallelogram with adjacent sides OA and OC, then

$$\text{area of the quadrilateral } OABC \text{ is equal to } \frac{\text{area of } OABC}{\text{area of } S}$$

is equal to:

(1) 6

(2) 10

(3) 7

(4) 8

---

9. If $\log_e a$, $\log_e b$, $\log_e c$ are in an A.P. and $\log_e a - \log_e 2b$, $\log_e 2b - \log_e 3c$, $\log_e 3c - \log_e a$ are also in an A.P., then $a : b : c$ is equal to:

(1) $9 : 6 : 4$

(2) $16 : 4 : 1$

(3) $25 : 10 : 4$

(4) $6 : 3 : 2$

collegedunia
India's largest Student Review Platform

10. If

$$\int \frac{\sin^3 x + \cos^3 x}{\sin^3 x \cos^3 x \cdot \sin(x-\theta)}\, dx = A\frac{\cos\theta \tan x - \sin\theta}{\sin^2\theta} + B\frac{\cos\theta - \sin\theta \cot x}{\cos^2\theta} + C,$$

where C is the integration constant, then AB is equal to:

(1) $4\csc(2\theta)$

(2) $4\sec\theta$

(3) $2\sec\theta$

(4) $8\csc(2\theta)$

---

11. The distance of the point $(2,3)$ from the line $2x-3y+28=0$, measured parallel to the line $\sqrt{3}x-y+1=0$, is equal to

(1) $4\sqrt{2}$

(2) $6\sqrt{3}$

(3) $3+4\sqrt{2}$

(4) $4+6\sqrt{3}$

---

12. If $\sin\left(\frac{y}{x}\right) = \log_e|x| + \frac{\alpha}{2}$ is the solution of the differential equation

$$x\cos\left(\frac{y}{x}\right)\frac{dy}{dx} = y\cos\left(\frac{y}{x}\right) + x$$

and $y(1) = \frac{\pi}{3}$, then α^2 is equal to:

(1) 3

(2) 12

(3) 4

(4) 9

collegedunia
India's largest Student Review Platform

13. If each term of a geometric progression $a_1, a_2, a_3, \ldots$ with $a_1 = \frac{1}{8}$ and $a_2 \neq a_1$, is the arithmetic mean of the next two terms and $S_n = a_1 + a_2 + \cdots + a_n$, then $S_{20} - S_{18}$ is equal to

(1) 2^{15}

(2) -2^{18}

(3) 2^{18}

(4) -2^{15}

---

14. Let A be the point of intersection of the lines $3x + 2y = 14$, $5x - y = 6$ and B be the point of intersection of the lines $4x + 3y = 8$, $6x + y = 5$. The distance of the point $P(5, -2)$ from the line AB is

(1) $\frac{13}{2}$

(2) 8

(3) $\frac{5}{2}$

(4) 6

---

15. Let $x = \frac{m}{n}$ (where m and n are co-prime natural numbers) be a solution of the equation $\cos\left(2\sin^{-1} x\right) = \frac{1}{9}$ and let α, β ($\alpha > \beta$) be the roots of the equation $mx^2 - nx - m + n = 0$. Then the point (α, β) lies on the line

(1) $3x + 2y = 2$

(2) $5x - 8y = -9$

(3) $3x - 2y = -2$

(4) $5x + 8y = 9$

---

collegedunia
India's largest Student Review Platform

16. The function $f(x) = \frac{x}{x^2-6x-16}$**,** $x \in \mathbb{R} - \{-2, 8\}$

(1) decreases in $(-2, 8)$ and increases in $(-\infty, -2) \cup (8, \infty)$

(2) decreases in $(-\infty, -2) \cup (-2, 8) \cup (8, \infty)$

(3) decreases in $(-\infty, -2)$ and increases in $(8, \infty)$

(4) increases in $(-\infty, -2) \cup (-2, 8) \cup (8, \infty)$

---

17. Let $y = \log_e\left(\frac{1-x^2}{1+x^2}\right)$**,** $-1 < x < 1$**. Then at** $x = \frac{1}{2}$**, the value of** $225(y' - y'')$ **is equal to**

(1) 732

(2) 746

(3) 742

(4) 736

---

18. If R **is the smallest equivalence relation on the set** $\{1, 2, 3, 4\}$ **such that** $\{(1, 2), (1, 3)\} \subseteq R$**, then the number of elements in** R **is**

(1) 10

(2) 12

(3) 8

(4) 15

---

19. An integer is chosen at random from the integers $1, 2, 3, \ldots, 50$**. The probability that the chosen integer is a multiple of at least one of 4, 6, and 7 is**

(1) $\frac{8}{25}$

(2) $\frac{21}{50}$

(3) $\frac{9}{50}$

(4) $\frac{14}{25}$

collegedunia
India's largest Student Review Platform

20. Let a unit vector $\vec{u} = x\hat{i} + y\hat{j} + z\hat{k}$ make angles $\frac{\pi}{2}$, $\frac{\pi}{3}$, and $\frac{2\pi}{3}$ with the vectors $\frac{1}{\sqrt{2}}\hat{i} + \frac{1}{\sqrt{2}}\hat{k}$, $\frac{1}{\sqrt{2}}\hat{i} + \frac{1}{\sqrt{2}}\hat{j}$, and $\frac{1}{\sqrt{2}}\hat{j} + \frac{1}{\sqrt{2}}\hat{k}$ respectively. If

$$\vec{v} = \frac{1}{\sqrt{2}}\hat{i} + \frac{1}{\sqrt{2}}\hat{j} + \frac{1}{\sqrt{2}}\hat{k},$$

then $|\vec{u} - \vec{v}|^2$ is equal to

(1) $\frac{11}{2}$

(2) $\frac{5}{2}$

(3) 9

(4) 7

---

21. Let α, β be the roots of the equation $x^2 - \sqrt{6}x + 3 = 0$ such that $\mathrm{Im}(\alpha) > \mathrm{Im}(\beta)$. Let a, b be integers not divisible by 3 and n be a natural number such that $\frac{\alpha^{99}}{\beta} + \alpha^{98} = 3^n(a+ib)$, $i = \sqrt{-1}$. Then $n + a + b$ is equal to

(1) 49

(2) 50

(3) 51

(4) 52

---

22. Let for any three distinct consecutive terms a, b, c of an A.P., the lines $ax+by+c = 0$ be concurrent at the point P and $Q(\alpha, \beta)$ be a point such that the system of equations

$$x + y + z = 6,$$

$$2x + 5y + \alpha z = \beta$$

$$x + 2y + 3z = 4$$

has infinitely many solutions. Then $(PQ)^2$ is equal to _____.

collegedunia
India's largest Student Review Platform

23. Let $P(\alpha, \beta)$ be a point on the parabola $y^2 = 4x$. If P also lies on the chord of the parabola $x^2 = 8y$ whose midpoint is $\left(1, \frac{5}{4}\right)$. Then $(\alpha - 28)(\beta - 8)$ is equal to _____.

---

24. If $\int_{\frac{\pi}{6}}^{\frac{\pi}{2}} \sqrt{1 - \sin 2x}\, dx = \alpha + \beta\sqrt{2} + \gamma\sqrt{3}$, where α, β, and γ are rational numbers, then $3\alpha + 4\beta - \gamma$ is equal to _____.

---

25. Let the area of the region $\{(x, y) : 0 \le x \le 3, 0 \le y \le \min\{x^2 + 2, 2x + 2\}\}$ be A. Then $12A$ is equal to _____.

---

26. Let O be the origin, and M and N be the points on the lines

$$\frac{x-5}{4} = \frac{y-4}{1} = \frac{z-5}{3}$$

and

$$\frac{x+8}{12} = \frac{y+2}{5} = \frac{z+11}{9}$$

respectively, such that MN is the shortest distance between the given lines. Then $\frac{OM}{ON}$ is equal to _____.

---

27. Let

$$f(x) = \sqrt{\lim_{r \to x} \left(\frac{2r^2 \left(f(r)\right)^2 - f(x)f(r)}{r^2 - x^2} - re^{\frac{f(x)}{r}} \right)}$$

be differentiable in $(-\infty, 0) \cup (0, \infty)$ and $f(1) = 1$. Then the value of ea, such that $f(a) = 0$, is equal to _____.

---

collegedunia
India's largest Student Review Platform

28. Remainder when $64^{32^{32}}$ is divided by 9 is equal to _____.

---

29. Let the set $C = \{(x, y) \mid x^2 - 2^y = 2023, x, y \in \mathbb{N}\}$. Then $\sum_{(x,y)\in C}(x + y)$ is equal to _____.

---

30. Let the slope of the line $45x + 5y + 3 = 0$ be

$$\frac{27r_1 + \frac{9r_2}{2}}{3r_1}$$

for some $r_1, r_2 \in \mathbb{R}$. Then

$$\lim_{x\to 3}\left(\int_x^3 \frac{8t^2}{\frac{3r_1x}{2} - r_2x^2 - r_1x^3 - 3x}\,dt\right)$$

is equal to _____.

---

31. Two sources of light emit with a power of 200 W. The ratio of the number of photons of visible light emitted by each source having wavelengths 300 nm and 500 nm respectively, will be:

(1) $1 : 5$

(2) $1 : 3$

(3) $5 : 3$

(4) $3 : 5$

32.

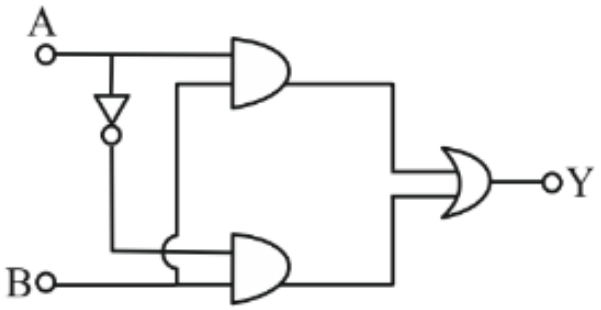

The truth table for this given circuit is:

collegedunia
India's largest Student Review Platform

(1)

A	B	Y
0	0	1
0	1	1
1	0	1
1	1	0

(2)

A	B	Y
0	0	0
0	1	1
1	0	0
1	1	1

(3)

A	B	Y
0	0	0
0	1	0
1	0	0
1	1	1

(4)

A	B	Y
0	0	1
0	1	0
1	0	1
1	1	0

---

33. A physical quantity Q is found to depend on quantities a, b, c by the relation $Q = \frac{a^4 b^3}{c^2}$. The percentage error in a, b, and c are 3%, 4%, and 5% respectively. Then, the percentage error in Q is:

(1) 66%

(2) 43%

(3) 34%

(4) 14%

---

34. In an a.c. circuit, voltage and current are given by:

$$V = 100\sin(100\,t)\,\text{V} \quad \text{and} \quad I = 100\sin\left(100\,t + \frac{\pi}{3}\right)\,\text{mA}$$

collegedunia
India's largest Student Review Platform

The average power dissipated in one cycle is:

(1) 5 W

(2) 10 W

(3) 2.5 W

(4) 25 W

---

35. The temperature of a gas having 2.0×10^{25} molecules per cubic meter at 1.38 atm (Given, $k = 1.38 \times 10^{-23}$ J K^{-1}) is:

(1) 500 K

(2) 200 K

(3) 100 K

(4) 300 K

---

36. A stone of mass 900 g is tied to a string and moved in a vertical circle of radius 1 m making 10 rpm. The tension in the string, when the stone is at the lowest point is (if $\pi^2 = 9.8$ and $g = 9.8$ m/s^2)

(1) 97 N

(2) 9.8 N

(3) 8.82 N

(4) 17.8 N

---

37. The bob of a pendulum was released from a horizontal position. The length of the pendulum is 10 m. If it dissipates 10% of its initial energy against air resistance, the speed with which the bob arrives at the lowest point is: [Use, $g = 10$ m/s^2]

(1) $6\sqrt{5}$ m/s

collegedunia
India's largest Student Review Platform

(2) $5\sqrt{6}$ m/s

(3) $5\sqrt{5}$ m/s

(4) $2\sqrt{5}$ m/s

---

38. If the distance between an object and its two times magnified virtual image produced by a curved mirror is 15 cm, the focal length of the mirror must be:

(1) 15 cm

(2) -12 cm

(3) -10 cm

(4) $\frac{10}{3}$ cm

---

39. Two particles X and Y having equal charges are being accelerated through the same potential difference. Thereafter they enter normally in a region of uniform magnetic field and describe circular paths of radii R_1 and R_2, respectively. The mass ratio of X and Y is:

(1) $\left(\frac{R_2}{R_1}\right)^2$

(2) $\left(\frac{R_1}{R_2}\right)^2$

(3) $\frac{R_1}{R_2}$

(4) $\frac{R_2}{R_1}$

---

40. In Young's double slit experiment, light from two identical sources are superimposing on a screen. The path difference between the two lights reaching at a point on the screen is $\frac{7\lambda}{4}$. The ratio of intensity of fringe at this point with respect to the maximum intensity of the fringe is:

(1) $\frac{1}{2}$

collegedunia
India's largest Student Review Platform

(2) $\frac{3}{4}$

(3) $\frac{1}{3}$

(4) $\frac{1}{4}$

---

41. A small liquid drop of radius R is divided into 27 identical liquid drops. If the surface tension is T, then the work done in the process will be:

(1) $8\pi R^2 T$

(2) $3\pi R^2 T$

(3) $\frac{1}{8}\pi R^2 T$

(4) $4\pi R^2 T$

42.

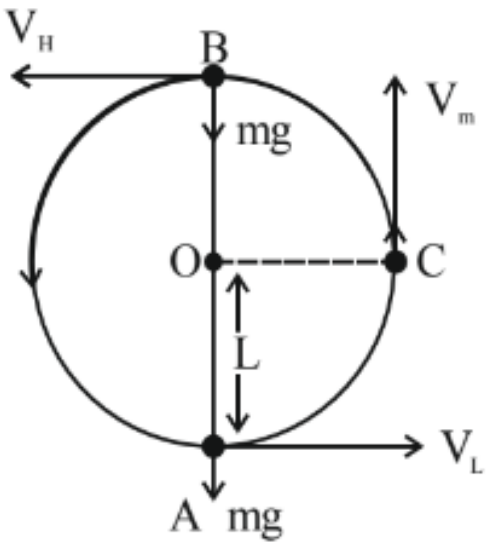

A bob of mass m is suspended by a light string of length L. It is imparted a minimum horizontal velocity at the lowest point A such that it just completes a half circle reaching the topmost position B. The ratio of kinetic energies $\frac{(\text{K.E.})_A}{(\text{K.E.})_B}$ is:

(1) $\frac{3}{2}$

(2) $\frac{5}{1}$

(3) $\frac{2}{5}$

(4) $\frac{1}{5}$

collegedunia
India's largest Student Review Platform

43. A wire of length L and radius r is clamped at one end. If its other end is pulled by a force F, its length increases by l. If the radius of the wire and the applied force both are reduced to half of their original values, keeping the original length constant, the increase in length will become:

(1) 3 times

(2) $\frac{3}{2}$ times

(3) 4 times

(4) 2 times

---

44. A planet takes 200 days to complete one revolution around the Sun. If the distance of the planet from the Sun is reduced to one fourth of the original distance, how many days will it take to complete one revolution?

(1) 25

(2) 50

(3) 100

(4) 20

---

45. A plane electromagnetic wave of frequency 35 MHz travels in free space along the X-direction. At a particular point (in space and time) $\vec{E} = 9.6\,\hat{j}$ V/m. The value of magnetic field at this point is:

(1) $3.2 \times 10^{-8}\,\hat{k}$ T

(2) $3.2 \times 10^{-8}\,\hat{i}$ T

(3) $9.6\,\hat{i}$ T

(4) $9.6 \times 10^{-8}\,\hat{k}$ T

collegedunia
India's largest Student Review Platform

46.

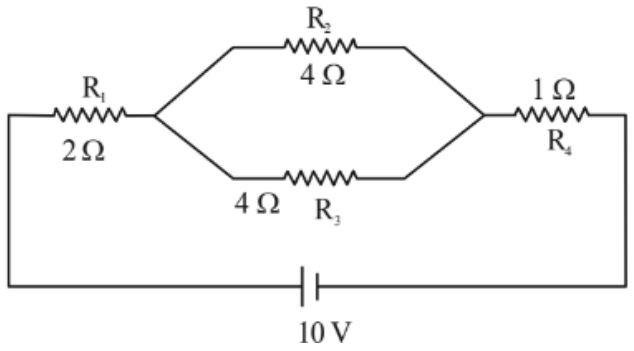

In the given circuit, the current in resistance R_1 is:

(1) 1 A

(2) 1.5 A

(3) 2 A

(4) 2.5 A

---

47. A particle is moving in a straight line. The variation of position x as a function of time t is given as $x = (t^3 - 6t^2 + 20t + 15)$ m. The velocity of the body when its acceleration becomes zero is:

(1) 4 m/s

(2) 8 m/s

(3) 10 m/s

(4) 6 m/s

---

48. N moles of a polyatomic gas ($f = 6$) must be mixed with two moles of a monoatomic gas so that the mixture behaves as a diatomic gas. The value of N is:

(1) 6

(2) 3

(3) 4

collegedunia
India's largest Student Review Platform

(4) 2

---

49. Given below are two statements:

Statement I: Most of the mass of the atom and all its positive charge are concentrated in a tiny nucleus and the electrons revolve around it, is Rutherford's model.

Statement II: An atom is a spherical cloud of positive charges with electrons embedded in it, is a special case of Rutherford's model.

In light of the above statements, choose the most appropriate from the options given below.

(1) Both statement I and statement II are false

(2) Statement I is false but statement II is true

(3) Statement I is true but statement II is false

(4) Both statement I and statement II are true

---

50. An electric field is given by $\vec{E} = (6\hat{i} + 5\hat{j} + 3\hat{k})$ N/C. The electric flux through a surface area of $30\,\text{m}^2$ lying in the YZ-plane (in SI units) is:

(1) 90

(2) 150

(3) 180

(4) 60

---

51. Two metallic wires P and Q have the same volume and are made up of the same material. If their areas of cross sections are in the ratio 4 : 1 and force F_1 is applied to P, an extension of Δl is produced. The force which is required to produce the same extension in Q is F_2. The value of $\frac{F_1}{F_2}$ is:

collegedunia
India's largest Student Review Platform

(1) 16

(2) 8

(3) 4

(4) 2

---

52. A horizontal straight wire 5 m long extending from east to west falling freely at right angles to the horizontal component of Earth's magnetic field 0.60×10^{-4} Wb/m^2. The instantaneous value of emf induced in the wire when its velocity is 10 m/s is:

(1) 1×10^{-3} V

(2) 2×10^{-3} V

(3) 3×10^{-3} V

(4) 4×10^{-3} V

---

53. Hydrogen atom is bombarded with electrons accelerated through a potential difference of V, which causes excitation of hydrogen atoms. If the experiment is being performed at $T = 0$ K, the minimum potential difference needed to observe any Balmer series lines in the emission spectra will be $\frac{\alpha}{10} V$, where $\alpha =$ _.

(1) 121

(2) 12

(3) 13

(4) 1

---

54. A charge of 4.0 μC is moving with a velocity of 4.0×10^6 ms^{-1} along the positive y-axis under a magnetic field $\vec{B}$ of strength $\left(2\hat{k}\right)$ T.$The force acting on the charge is x\hat{i}$ N. The value of x is:

collegedunia
India's largest Student Review Platform

(1) 16

(2) 32

(3) 64

(4) 48

---

55. A simple harmonic oscillator has an amplitude A and time period 6π seconds. Assuming the oscillation starts from its mean position, the time required by it to travel from $x = A$ to $x = \frac{\sqrt{3}}{2}A$ will be $\frac{\pi}{x}$ s, where $x =$ _:

(1) 4

(2) 3

(3) 2

(4) 1

56.

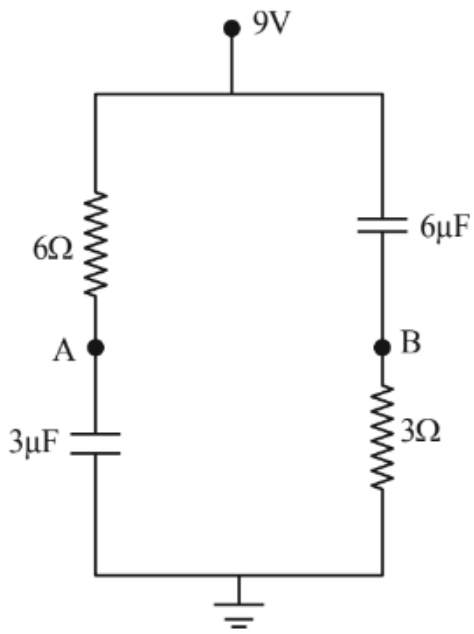

In the given figure, the charge stored in the 6 μF capacitor, when points A and B are joined by a connecting wire, is ____ μC.

(1) 18

collegedunia
India's largest Student Review Platform

(2) 36

(3) 72

(4) 54

---

57. In a single slit diffraction pattern, a light of wavelength 6000 Å is used. The distance between the first and third minima in the diffraction pattern is found to be 3 mm when the screen is placed 50 cm away from slits. The width of the slit is _____ $\times 10^{-4}$ m.

58.

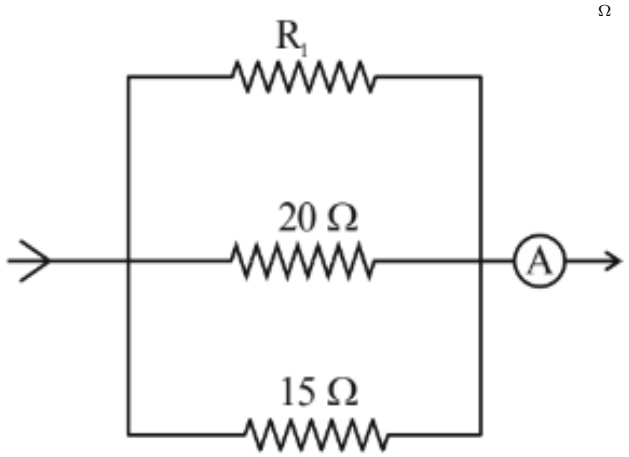

In the given circuit, the current flowing through the resistance $20\,\Omega$ is 0.3 A, while the ammeter reads 0.9 A. The value of R_1 is _____ Ω.

(1) 20

(2) 30

(3) 10

(4) 5

---

59. A particle is moving in a circle of radius 50 cm in such a way that at any instant the normal and tangential components of its acceleration are equal. If its speed at $t = 0$ is 4 m/s, the time taken to complete the first revolution will be $\frac{1}{\alpha}\left[1 - e^{-2\alpha t}\right]$ s, where $\alpha =$ _____.

collegedunia
India's largest Student Review Platform

60. A body of mass 5 kg moving with a uniform speed $3\sqrt{2}$ m/s in the X - Y plane along the line $y = x + 4$. The angular momentum of the particle about the origin will be _____ kg m^{2}s^{-1}.

61.

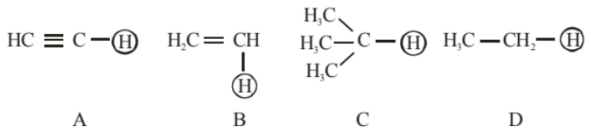

The ascending acidity order of the following H atoms is:

(1) $C < D < B < A$

(2) $A < B < C < D$

(3) $A < B < D < C$

(4) $D < C < B < A$

---

62. Match List I with List II

List I (Bio Polymer)	List II (Monomer)
A. Starch	I. nucleotide
B. Cellulose	II. α-glucose
C. Nucleic acid	III. β-glucose
D. Protein	IV. α-amino acid

Choose the correct answer from the options given below:

(1) A-II, B-I, C-III, D-IV

(2) A-IV, B-II, C-I, D-III

(3) A-I, B-III, C-IV, D-II

(4) A-II, B-III, C-I, D-IV

---

collegedunia
India's largest Student Review Platform

63. Match List I with List II

List I (Compound)	List II (pK value)
A. Ethanol	I. 10.0
B. Phenol	II. 15.9
C. m-Nitrophenol	III. 7.1
D. p-Nitrophenol	IV. 8.3

Choose the correct answer from the options given below:

(1) A-I, B-II, C-III, D-IV

(2) A-IV, B-I, C-II, D-III

(3) A-III, B-IV, C-I, D-II

(4) A-II, B-I, C-IV, D-III

---

64. Which of the following reactions is correct?

(1) $CH_3CH_2CH_2NH_2 \xrightarrow[H_2O]{HNO_2, 0°C} CH_3CH_2OH + N_2 + HCl$

(2) 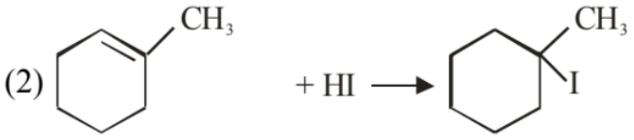

(3) 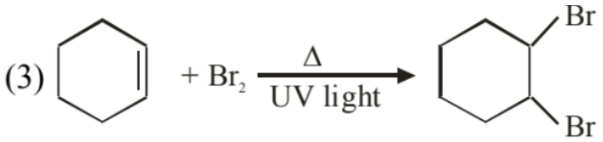

(4) $C_2H_5CONH_2 + Br_2 + NaOH$
$\rightarrow C_2H_5CH_2NH_2 + Na_2CO_3 + NaBr + H_2O$

65.

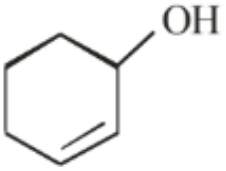

According to the IUPAC system, the compound shown is named as:

(1) Cyclohex-1-en-2-ol

(2) 1-Hydroxyhex-2-ene

collegedunia
India's largest Student Review Platform

(3) Cyclohex-1-en-3-ol

(4) Cyclohex-2-en-1-ol

---

66. The correct IUPAC name of $KMnO_4$ is:

(1) Potassium tetraoxopermanganate (VI)

(2) Potassium tetraoxidomanganate (VI)

(3) Dipotassium tetraoxidomanganate (VII)

(4) Potassium tetraoxidomanganese (VI)

---

67. A reagent which gives a brilliant red precipitate with Nickel ions in a basic medium is:

(1) Sodium nitroprusside

(2) Neutral $FeCl_3$

(3) Meta-dinitrobenzene

(4) Dimethyl glyoxime

---

68. Phenol treated with chloroform in the presence of sodium hydroxide, which is further hydrolyzed in the presence of an acid, results in:

(1) Salicylic acid

(2) Benzene-1,2-diol

(3) Benzene-1,3-diol

(4) 2-Hydroxybenzaldehyde

---

69. Match List I with List II

collegedunia
India's largest Student Review Platform

List I (Spectral Series for Hydrogen)	List II (Spectral Region/Higher Energy State)
A. Lyman	I. Infrared region
B. Balmer	II. UV region
C. Paschen	III. Infrared region
D. Pfund	IV. Visible region

Choose the correct answer from the options given below:

(1) A-II, B-III, C-I, D-IV

(2) A-I, B-III, C-II, D-IV

(3) A-II, B-IV, C-III, D-I

(4) A-I, B-II, C-III, D-IV

---

70. On passing a gas, X, through Nessler's reagent, a brown precipitate is obtained. The gas X is:

(1) H_2S

(2) CO_2

(3) NH_3

(4) Cl_2

---

71. The product A formed in the following reaction is:

$$C_6H_5NH_2 \xrightarrow{NaNO_2, HCl, 0^\circ C} A \xrightarrow{CuCl_2} \text{Product}$$

(1) 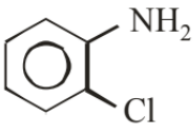

(2) 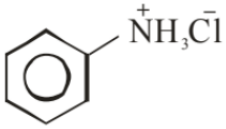

(3) 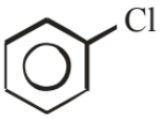

(4) 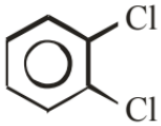

---

collegedunia
India's largest Student Review Platform

72.

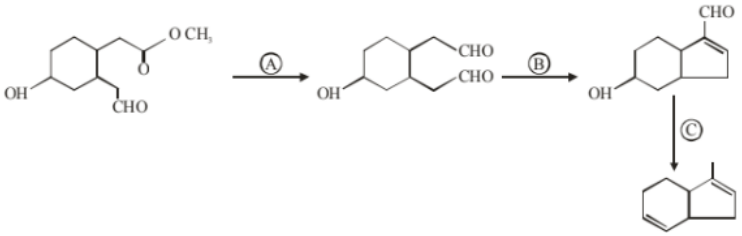

Identify the reagents used for the following conversion:

(1) A = $LiAlH_4$, B = $NaOH_{aq}$, C = NH_2NH_2/KOH, ethylene glycol

(2) A = $LiAlH_4$, B = $NaOH_{alc}$, C = Zn/HCl

(3) A = DIBAL-H, B = $NaOH_{aq}$, C = $NaOH_{alc}$

(4) A = DIBAL-H, B = $NaOH_{alc}$, C = Zn/HCl

---

73. Which of the following acts as a strong reducing agent? (Atomic number: Ce = 58, Eu = 63, Gd = 64, Lu = 71)

(1) Lu^{3+}

(2) Gd^{3+}

(3) Eu^{2+}

(4) Ce^{4+}

---

74. Chromatographic technique/s based on the principle of differential adsorption is/are

A. Column chromatography

B. Thin layer chromatography

C. Paper chromatography

Choose the most appropriate answer from the options given below:

(1) B only

(2) A only

(3) A & B only

(4) C only

collegedunia
India's largest Student Review Platform

75. Which of the following statements are correct about Zn, Cd and Hg?

A. They exhibit high enthalpy of atomization as the d-subshell is full.

B. Zn and Cd do not show variable oxidation states, while Hg shows +I and +II.

C. Compounds of Zn, Cd and Hg are paramagnetic in nature.

D. Zn, Cd and Hg are called soft metals.

Choose the most appropriate answer from the options given below:

(1) B, D only

(2) B, C only

(3) A, D only

(4) C, D only

---

76. The element having the highest first ionization enthalpy is

(1) Si

(2) Al

(3) N

(4) C

---

77. Alkyl halide is converted into alkyl isocyanide by reaction with

(1) NaCN

(2) NH_4CN

(3) KCN

(4) AgCN

---

collegedunia
India's largest Student Review Platform

78.

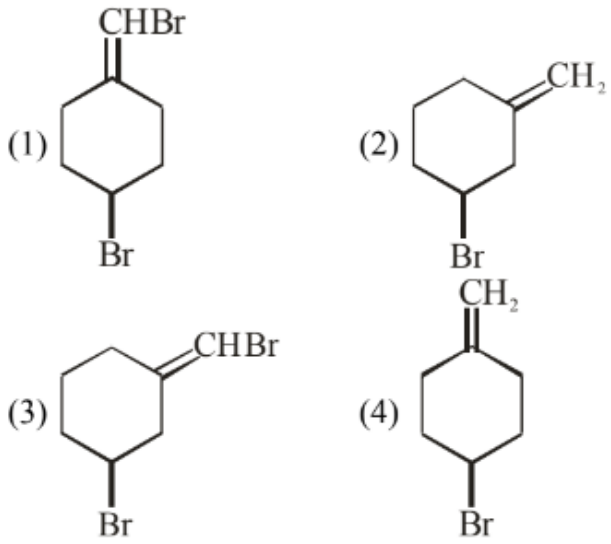

Which one of the following will show geometrical isomerism?

---

79. Given below are two statements:

Statement I: Fluorine has the most negative electron gain enthalpy in its group.

Statement II: Oxygen has the least negative electron gain enthalpy in its group.

In the light of the above statements, choose the most appropriate answer from the options given below:

(1) Both Statement I and Statement II are true

(2) Statement I is true but Statement II is false

(3) Both Statement I and Statement II are false

(4) Statement I is false but Statement II is true

---

80. Anomalous behaviour of oxygen is due to its

(1) Large size and high electronegativity

(2) Small size and low electronegativity

(3) Small size and high electronegativity

(4) Large size and low electronegativity

collegedunia
India's largest Student Review Platform

81. The total number of anti-bonding molecular orbitals, formed from 2s and 2p atomic orbitals in a diatomic molecule is _____.

---

82. The oxidation number of iron in the compound formed during the brown ring test for NO_3^- ion is _____.

---

83. The following concentrations were observed at 500 K for the formation of NH_3 from N_2 and H_2. At equilibrium: $[N_2] = 2 \times 10^{-2}$ M, $[H_2] = 3 \times 10^{-2}$ M, and $[NH_3] = 1.5 \times 10^{-2}$ M. The equilibrium constant for the reaction is _____.

---

84. The molality of 0.8 M H_2SO_4 solution (density $1.06\,g\,cm^{-3}$) is _____$\times 10^{-3}$ m.

---

85. If 50 mL of 0.5 M oxalic acid is required to neutralize 25 mL of NaOH solution, the amount of NaOH in 50 mL of given NaOH solution is _____ g.

---

86. The total number of 'Sigma' and Pi bonds in 2-formylhex-4-enoic acid is _____.

---

87. The half-life of radioisotopic bromine - 82 is 36 hours. The fraction which remains after one day is

$$\times 10^{-2}.$$

(Given antilog 0.2006 = 1.587)

collegedunia
India's largest Student Review Platform

88. Standard enthalpy of vaporisation for CCl_4 is 30.5 kJ mol^{-1}. Heat required for vaporisation of 284g of CCl_4 at constant temperature is ____ kJ. (Given molar mass in g mol^{-1}; C = 12, Cl = 35.5)

---

89. A constant current was passed through a solution of $AuCl_4^-$ ion between gold electrodes. After a period of 10.0 minutes, the increase in mass of cathode was 1.314 g. The total charge passed through the solution is _____ $\times 10^{-2}$ F. (Given atomic mass of Au = 197)

---

90. The total number of molecules with zero dipole moment among CH_4, BF_3, H_2O, HF, NH_3, CO_2, and SO_2 is _____.

---

collegedunia
India's largest Student Review Platform

JEE Main 29 Jan Shift 2 Answer Key

Question Number	Answer Key
1	1
2	4
3	4
4	3
5	3
6	1
7	3
8	4
9	1
10	4
11	4
12	1
13	4
14	4
15	4
16	2
17	4
18	1
19	2
20	2
21	1
22	4

collegedunia
India's largest Student Review Platform

23	2
24	3
25	3
26	1
27	2
28	1
29	3
30	2
31	1
32	1
33	2
34	4
35	1
36	1
37	1
38	2
39	3
40	3
41	3
42	1
43	3
44	1
45	2
46	2
47	2
48	2

collegedunia
India's largest Student Review Platform

49	30
50	60
51	1
52	4
53	4
54	2
55	4
56	2
57	4
58	4
59	3
60	3
61	3
62	4
63	3
64	3
65	1
66	3
67	4
68	3
69	4
70	3
71	4
72	1
73	417
74	815

collegedunia
India's largest Student Review Platform

75	4
76	22
77	63
78	56
79	2
80	3
81	4
82	1
83	417
84	815
85	4
86	22
87	63
88	56
89	2
90	3

collegedunia
India's largest Student Review Platform